Goin' Fishin'

Start

Jessica Lynn Robinson
Games, Sims and Virtual Learning
Summer 2011

1. What is the value of the underlined number? 45,<u>3</u>78

A. 300

B. 30

Oops! Try Again!

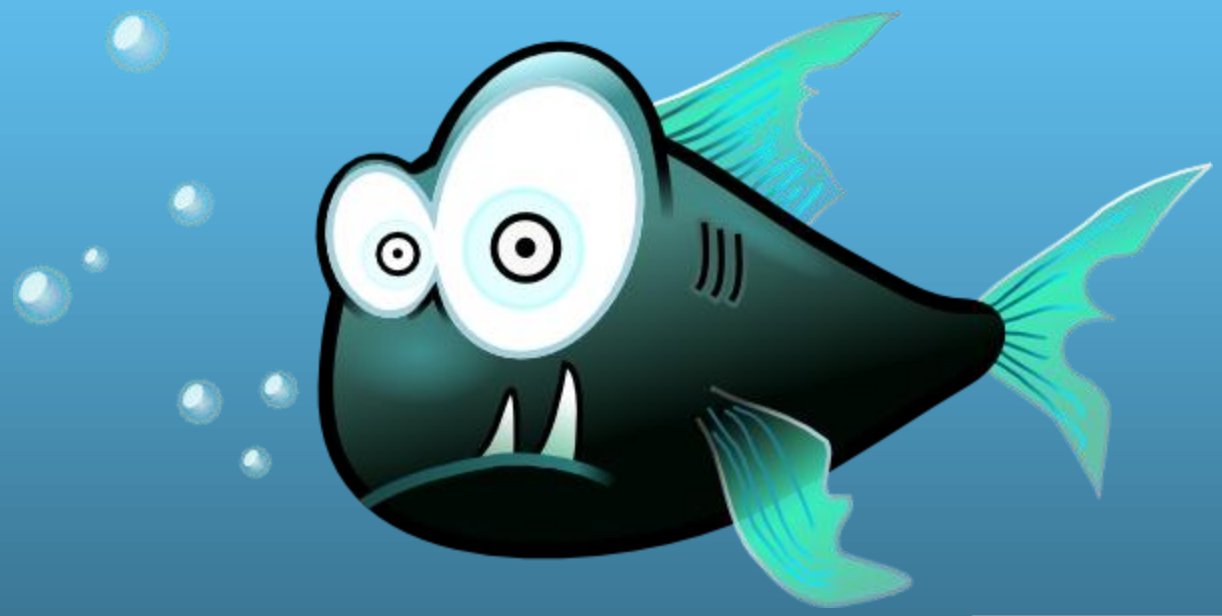

Click the fish to go back and try again.

Make sure you use your place value chart on your name tag.

Correct!

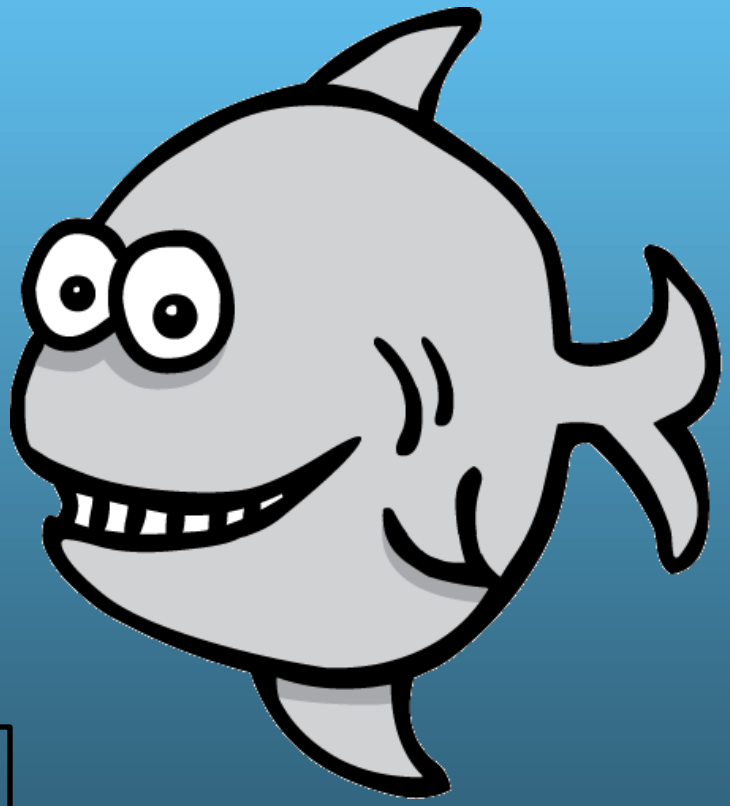

Click the fish to see your score question.

Scoring

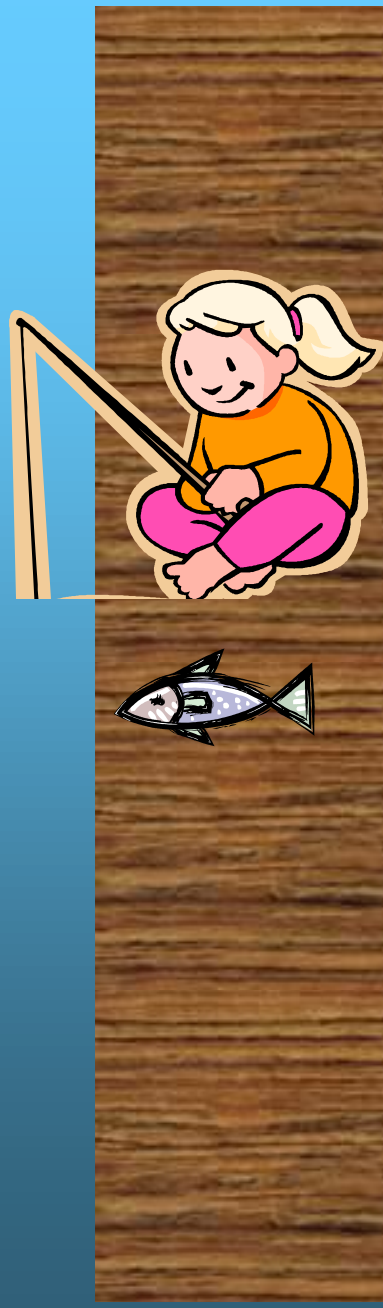

2. What is the value of the underlined number?

3<u>78</u>

A. 300

B. 30

Oops! Try Again!

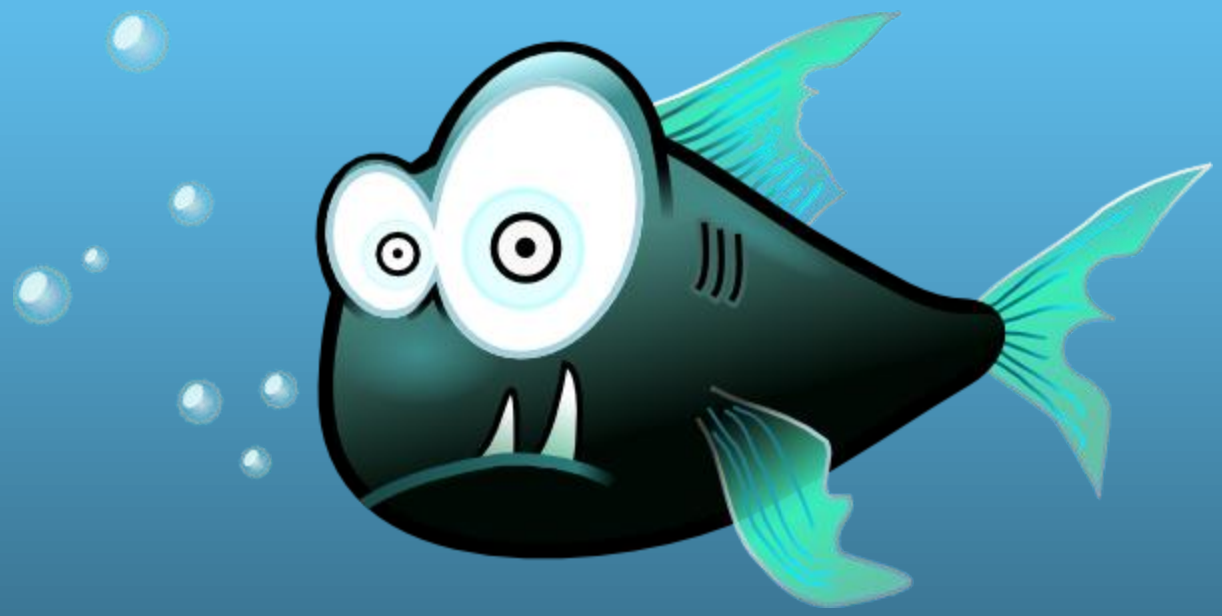

Click the fish to go back and try again.

hundreds	tens	ones

Correct!

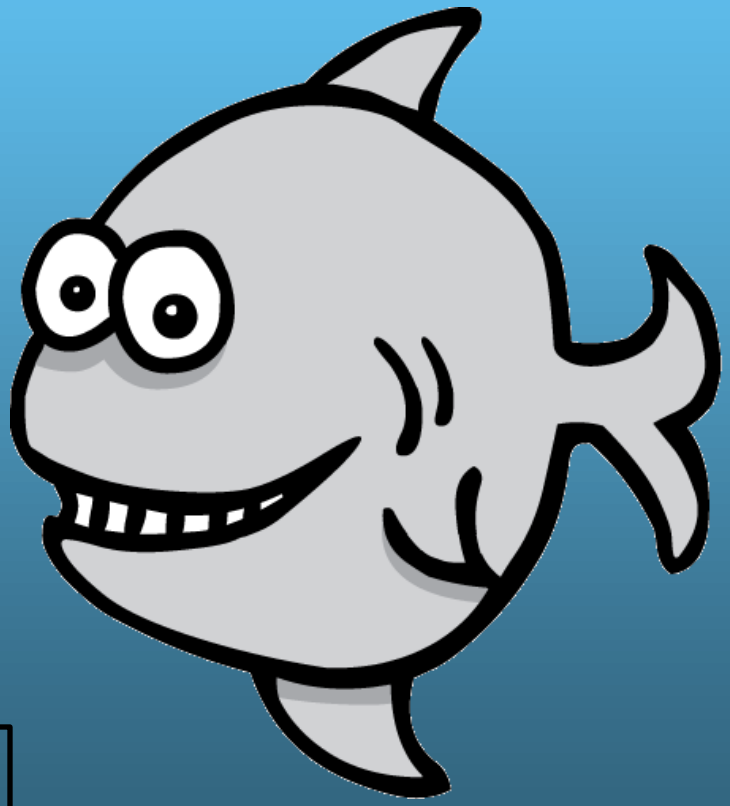

Click the fish to see your score question.

Scoring

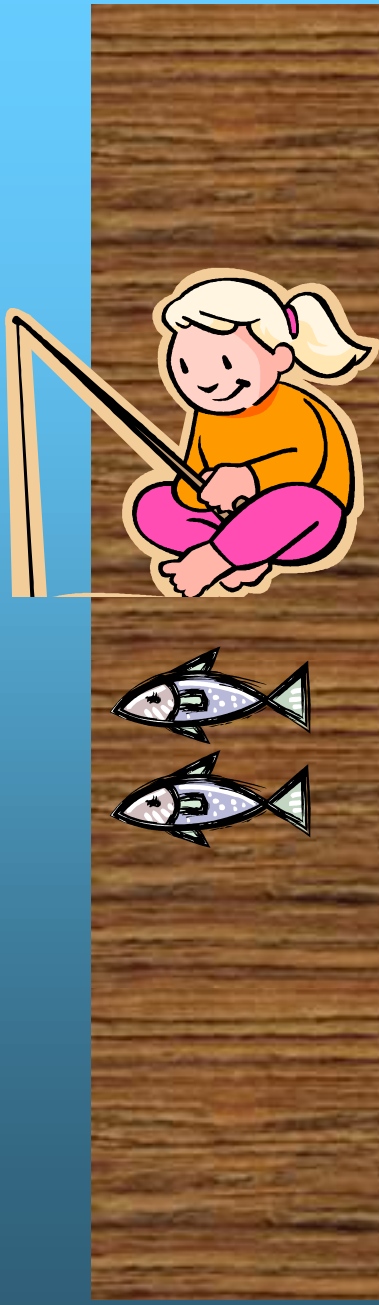

3. What is the value of the underlined number? 4,<u>5</u>21

A. 500

B. 5,000

Oops! Try Again!

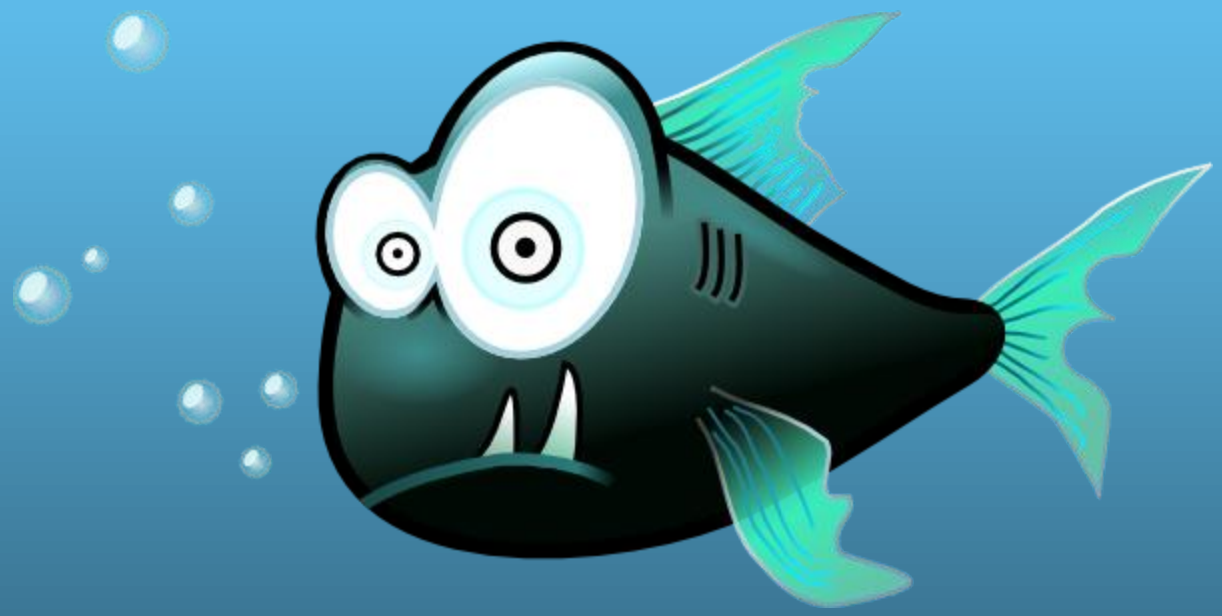

Click the fish to go back and try again.

Start with the ones place and count over. What place did find the underlined number?

Correct!

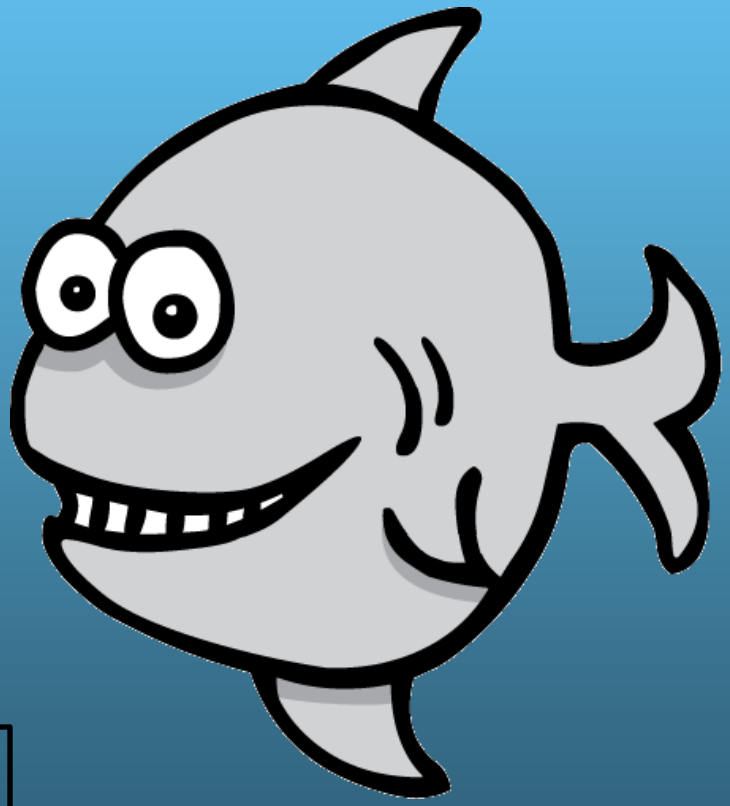

Click the fish to see your score question.

Scoring

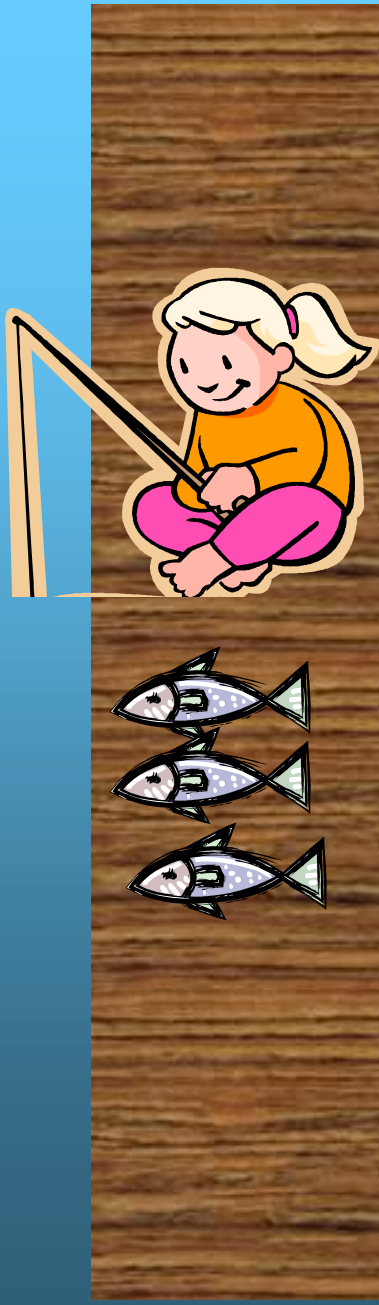

4. What is the value of the underlined number? 4,9<u>7</u>6

A. 7000

B. 70

Oops! Try Again!

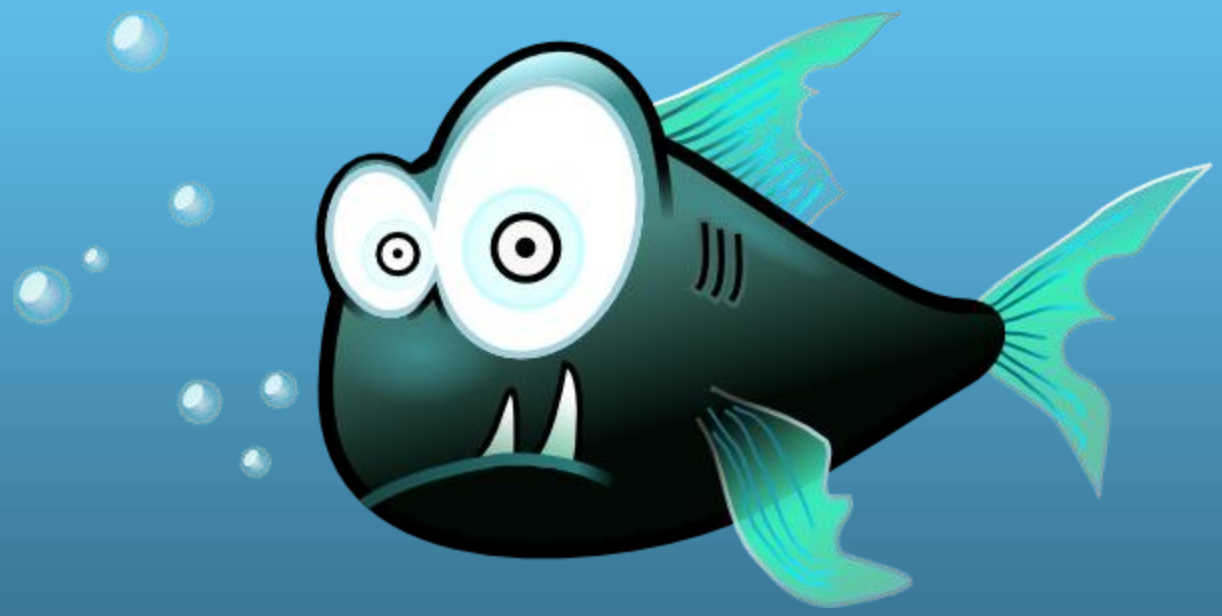

Click the fish to go back and try again.

hundreds	tens	ones

Correct!

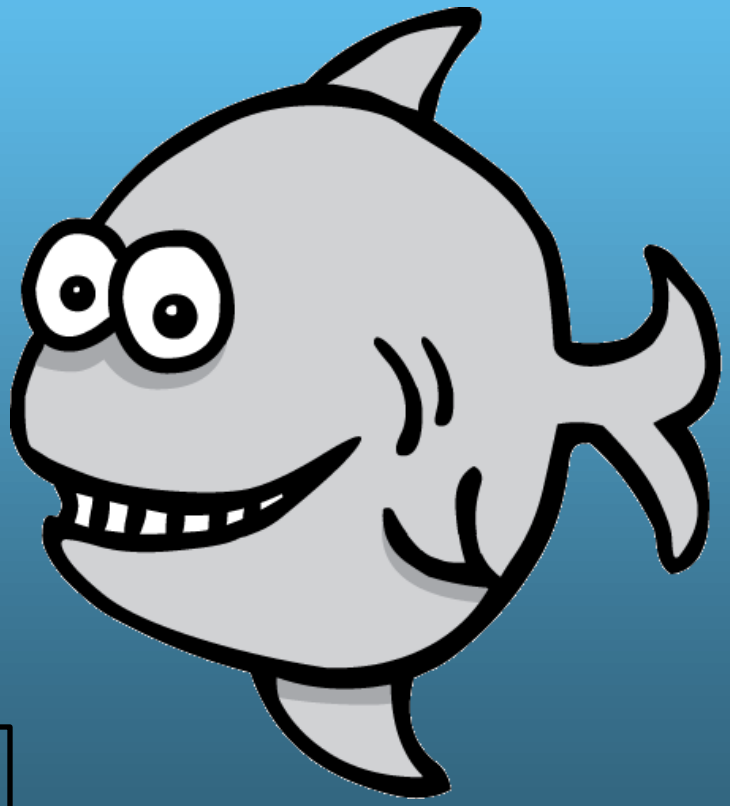

Click the fish to see your score question.

Scoring

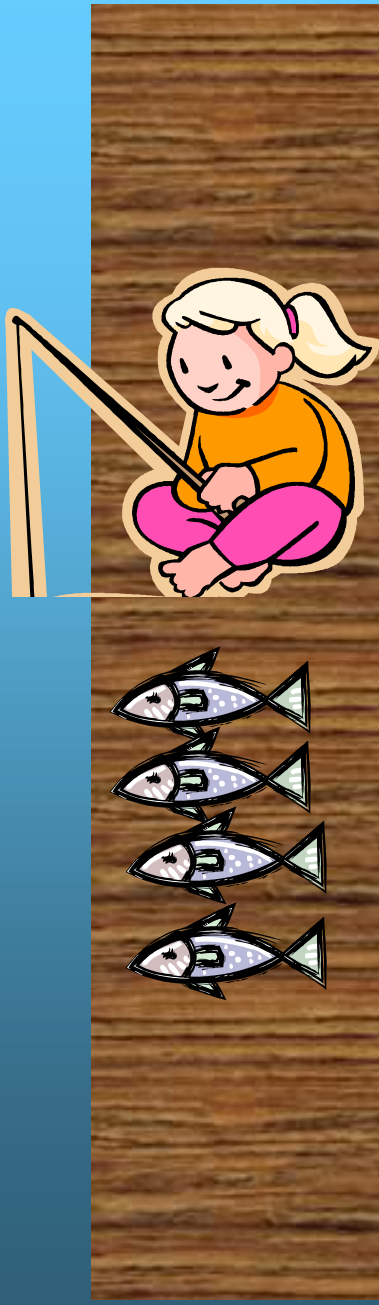

5. What is the value of the underlined number? 54,371

A. 1

B. 10

Oops! Try Again!

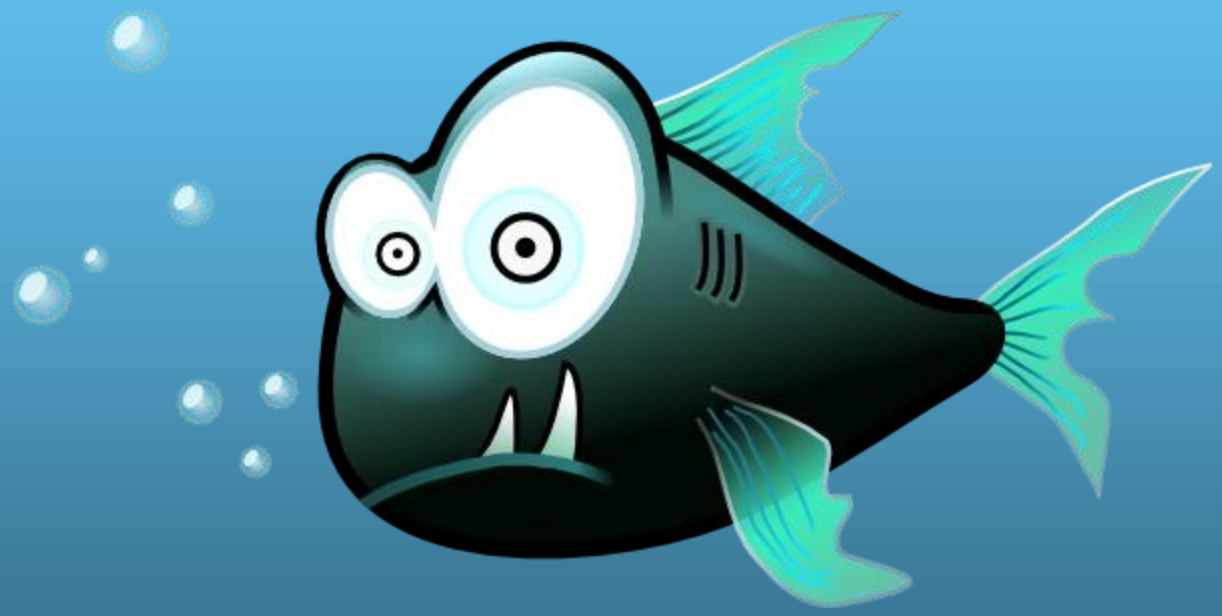

Click the fish to go back and try again.

It's ok…read the question carefully and try again!

Correct!

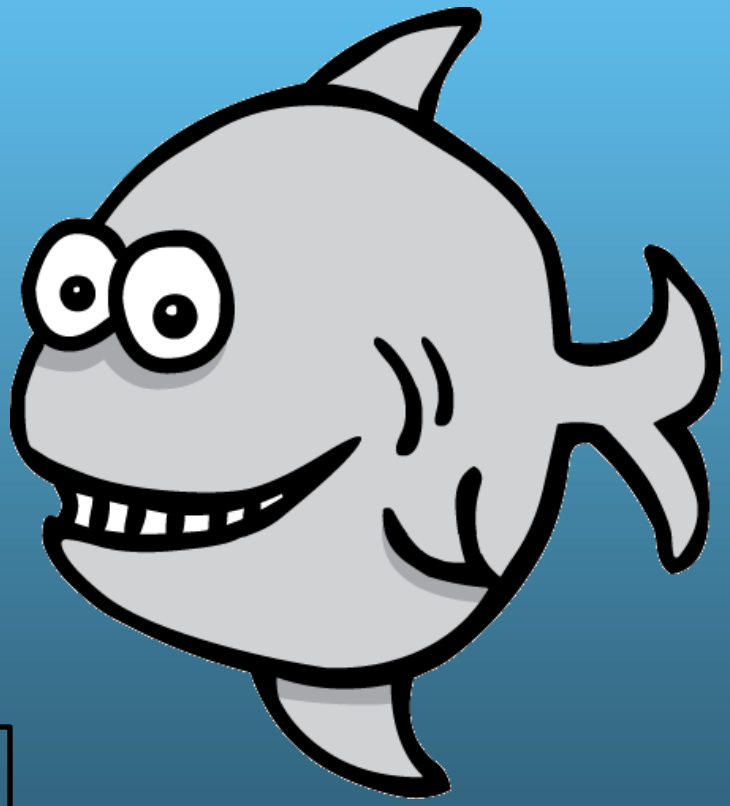

Click the fish to see your score question.

Scoring

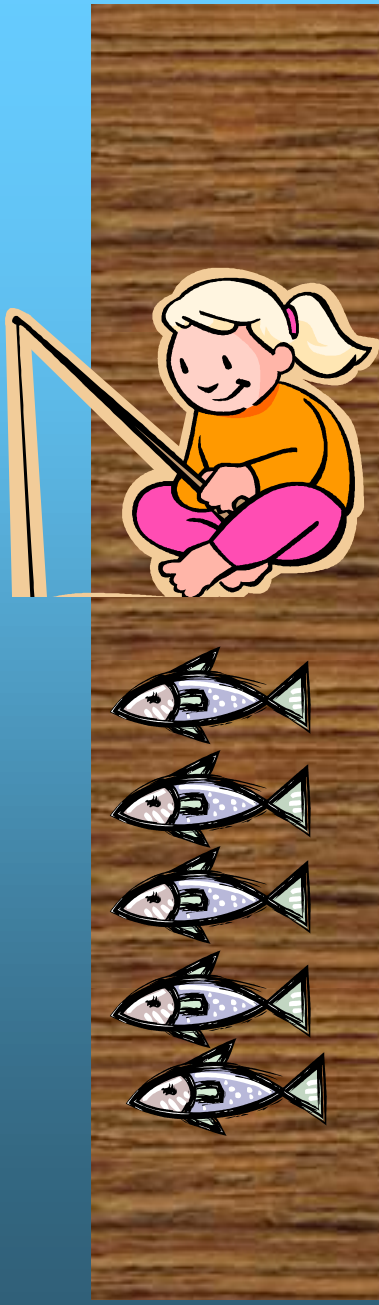

6. What is the value of the underlined number? 3<u>4</u>,571

A. 4000

B. 400

Oops! Try Again!

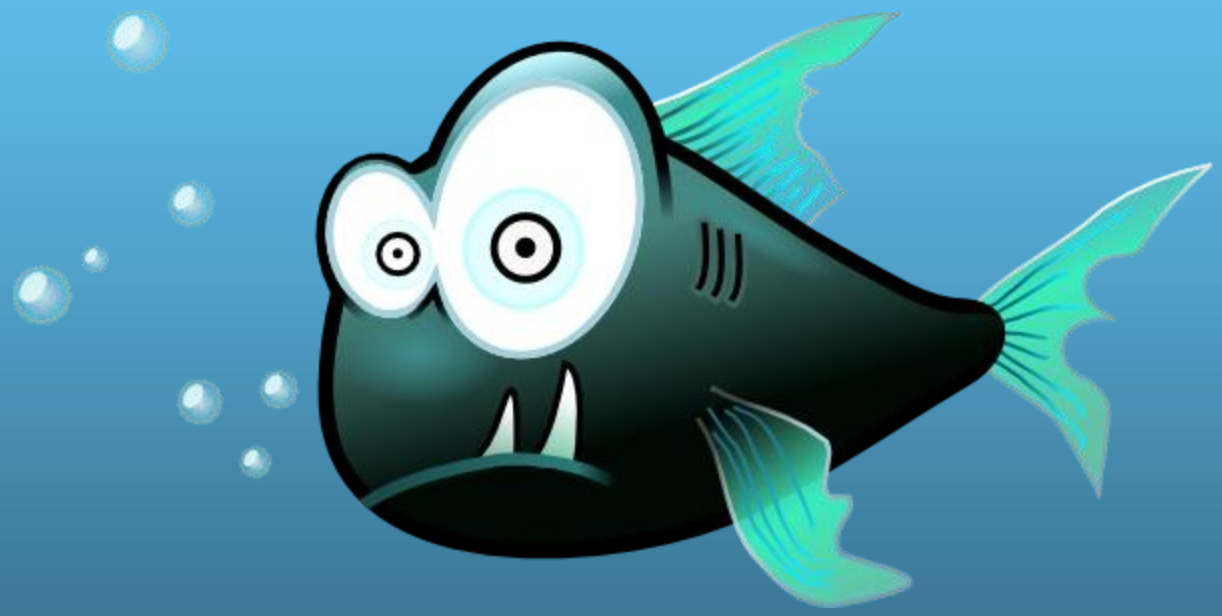

Click the fish to go back and try again.

thousands	hundreds	tens	ones

Correct!

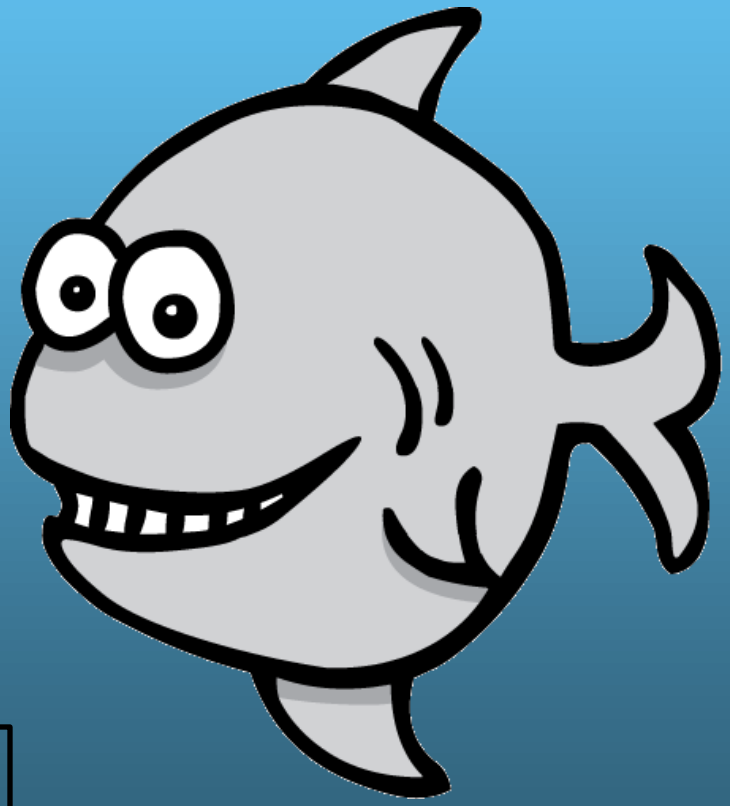

Click the fish to see your score question.

Scoring

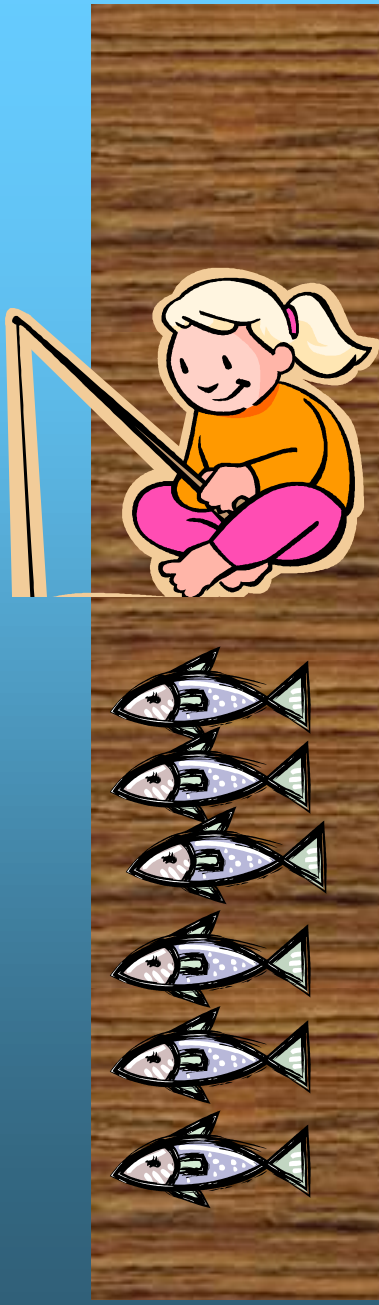

7. What is the place value of the underlined number?

5,256

A. Hundreds

B. Thousands

Oops! Try Again!

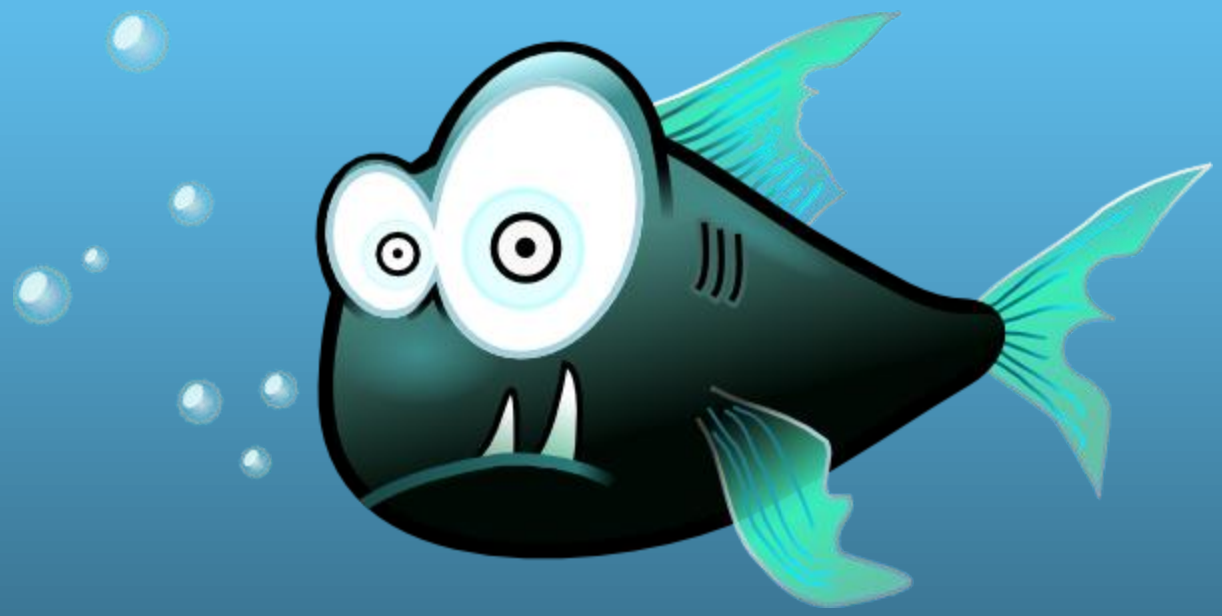

Click the fish to go back and try again.

What number goes beside the comma? Think real hard!

Correct!

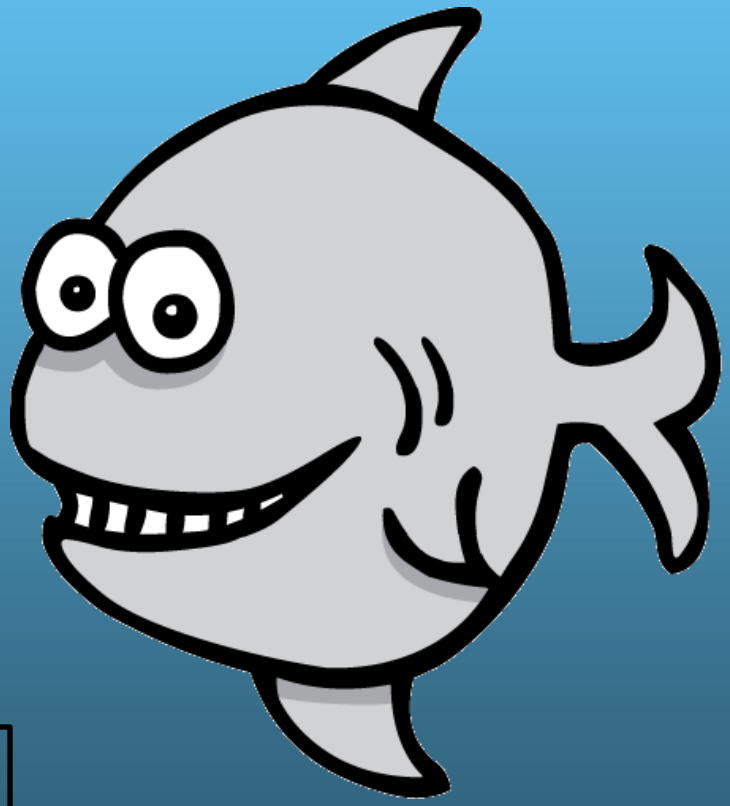

Click the fish to see your score question.

Scoring

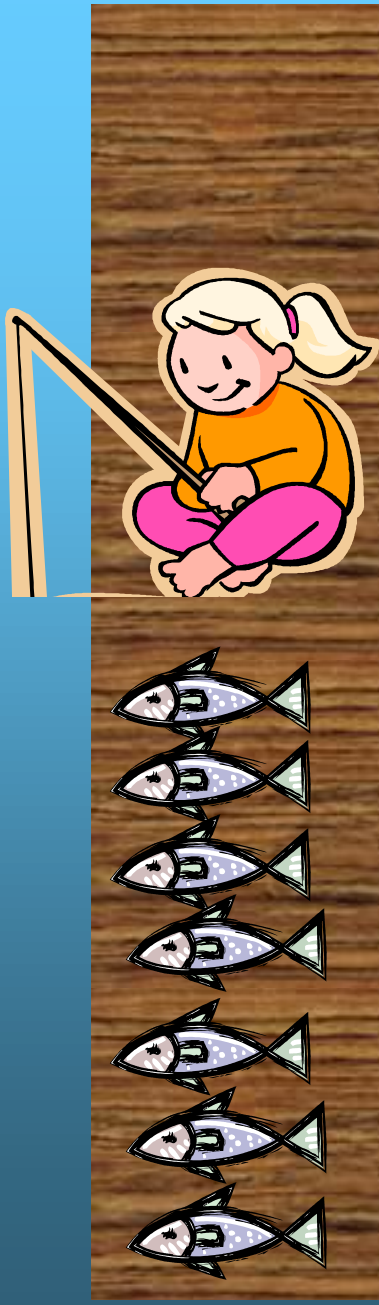

8. What is the place value of the underlined number?

43,5<u>8</u>7

A. Hundreds

B. Tens

Oops! Try Again!

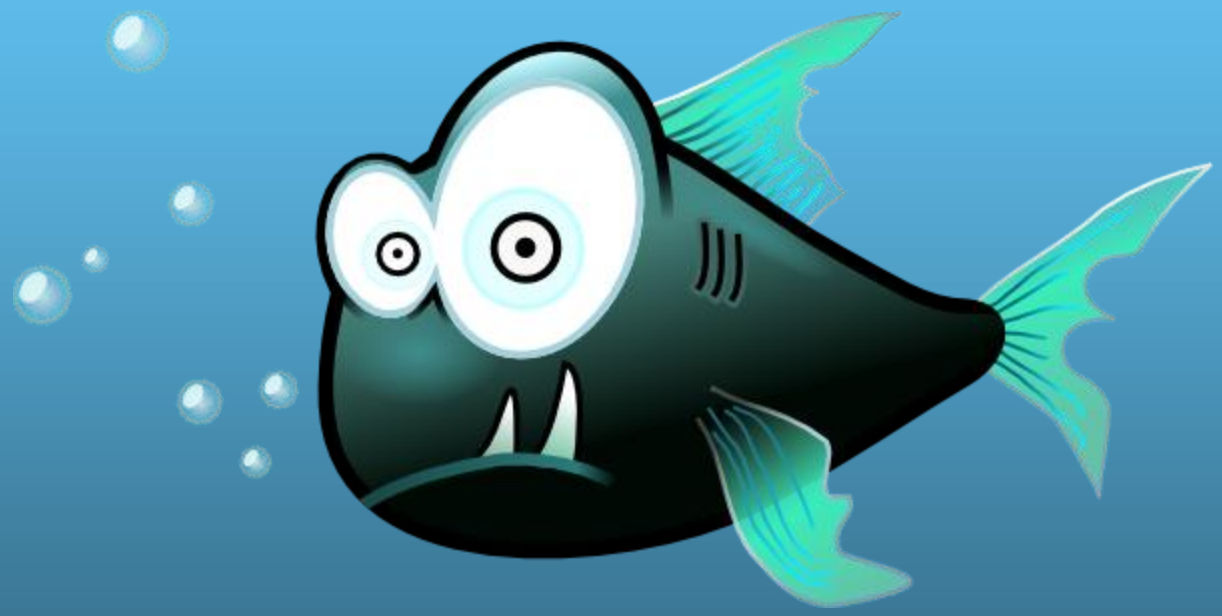

Click the fish to go back and try again.

hundreds	tens	ones

Correct!

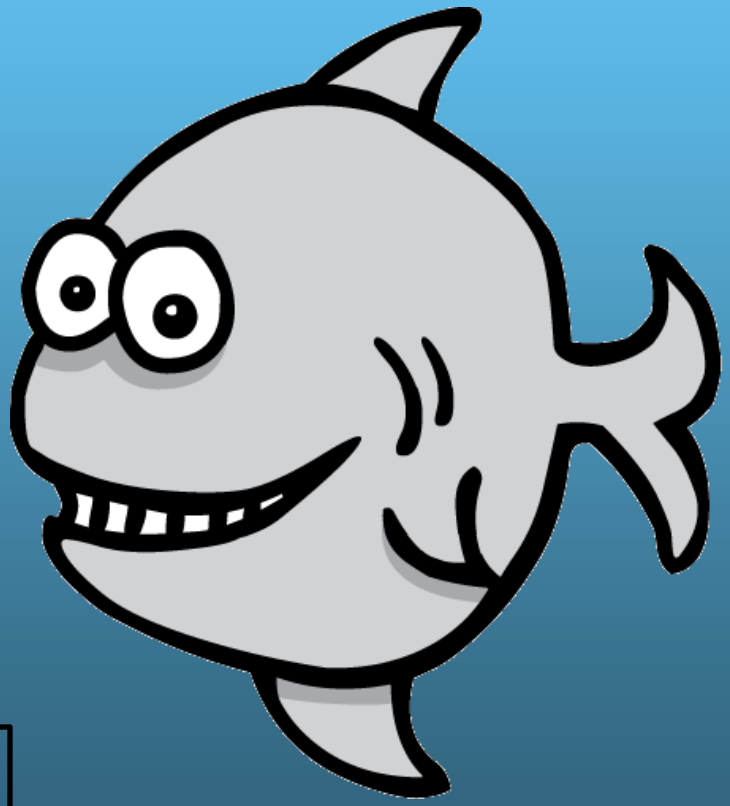

Click the fish to see your score question.

Scoring

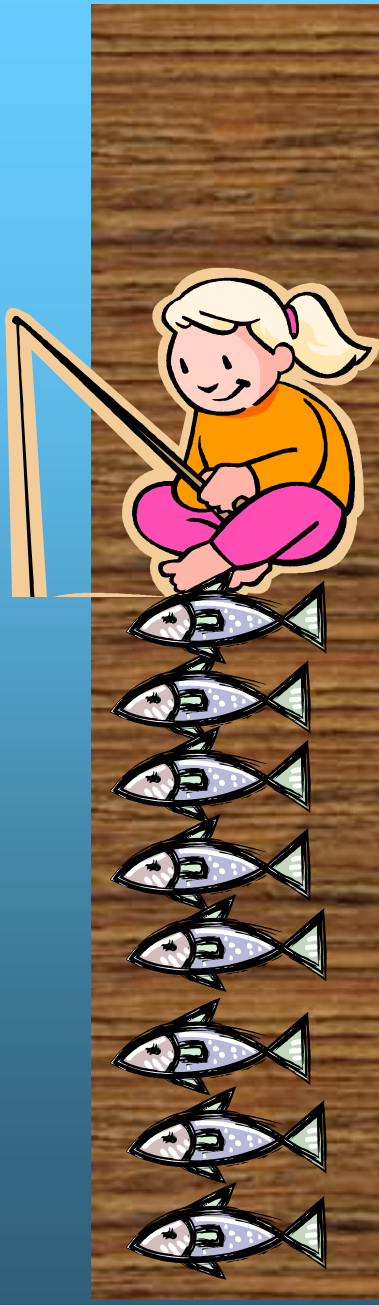

9. What is the place value of the underlined number?

6,43<u>2</u>

A. Ones

B. Thousands

Oops! Try Again!

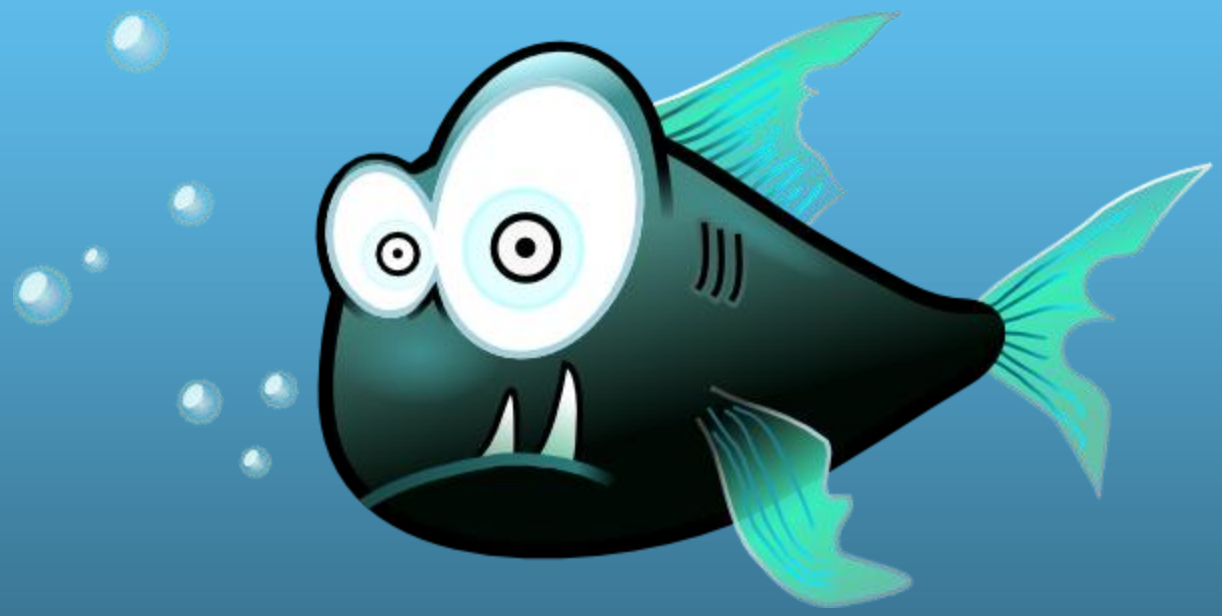

Click the fish to go back and try again.

Look at it again! Where is that two really at?

Correct!

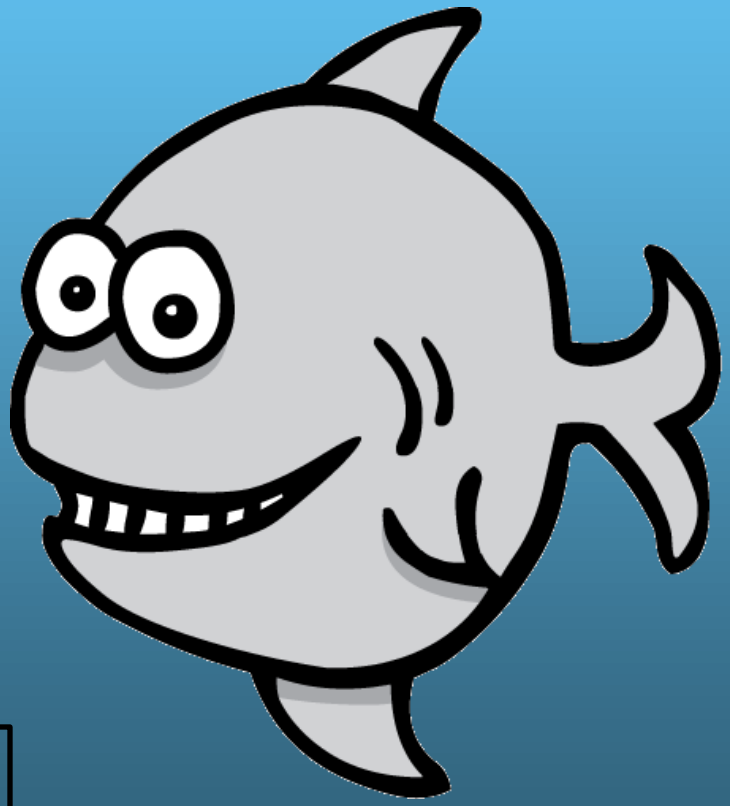

Click the fish to see your score question.

Scoring

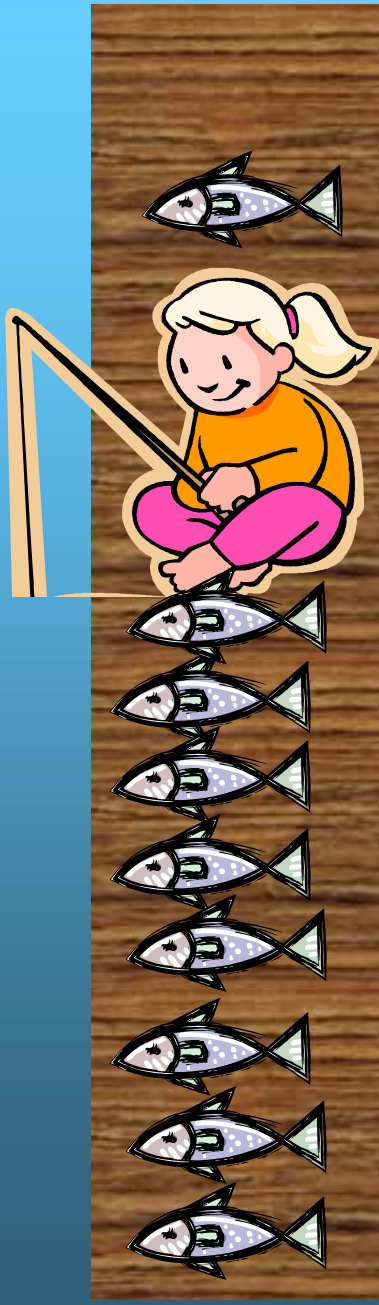

10. What is the place value of the underlined number?

7,9<u>0</u>1

A.
Tens

B.
Thousands

Oops! Try Again!

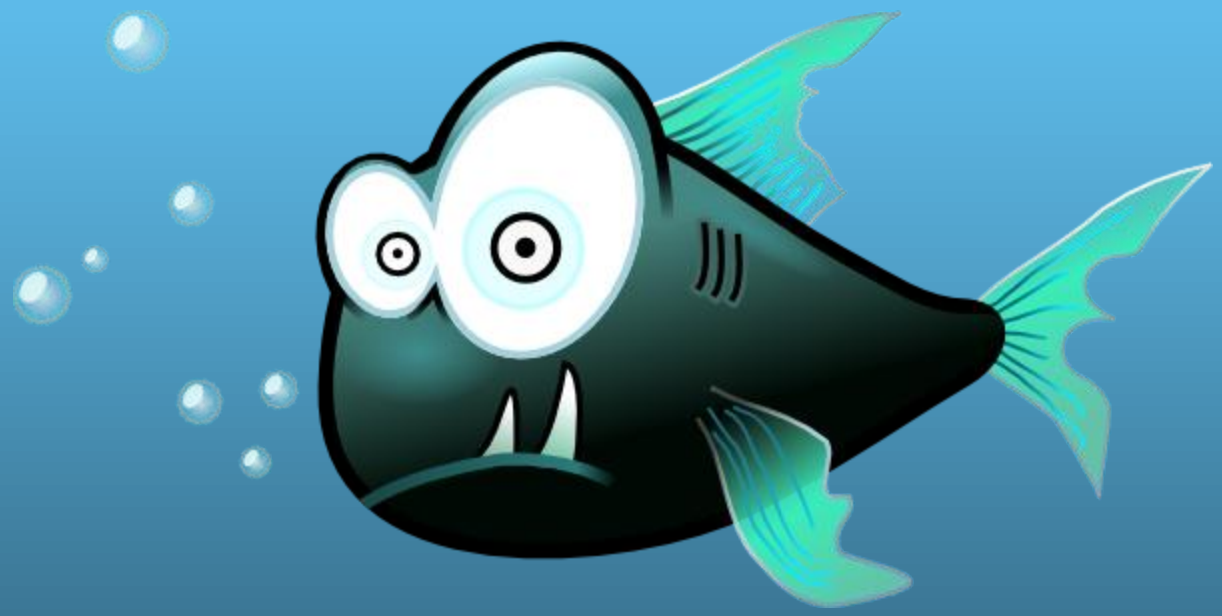

Click the fish to go back and try again.

That 0 isn't really a 0. What place value is it in? Look at it carefully!

Correct!

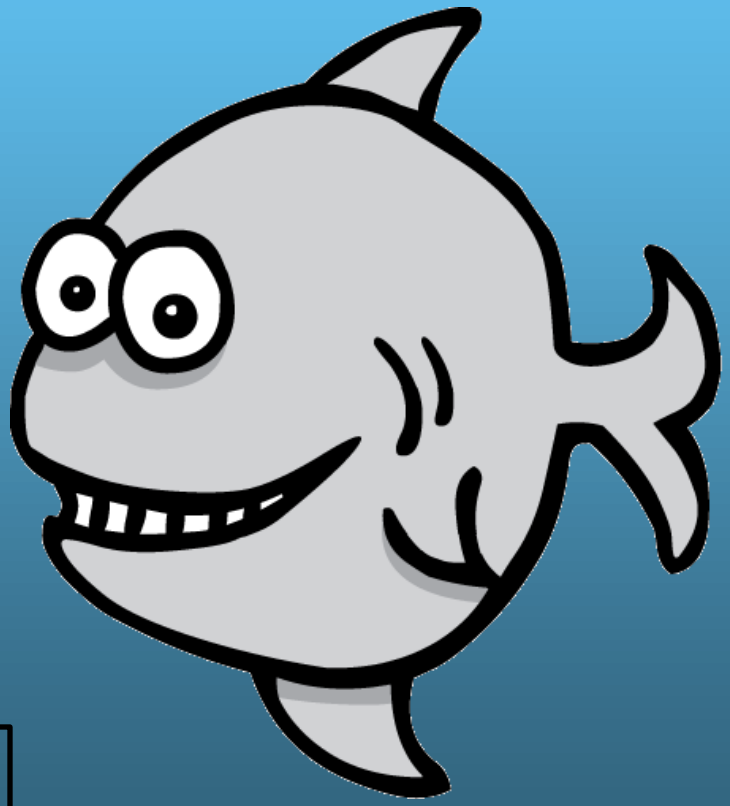

Click the fish to see your score question.

Scoring

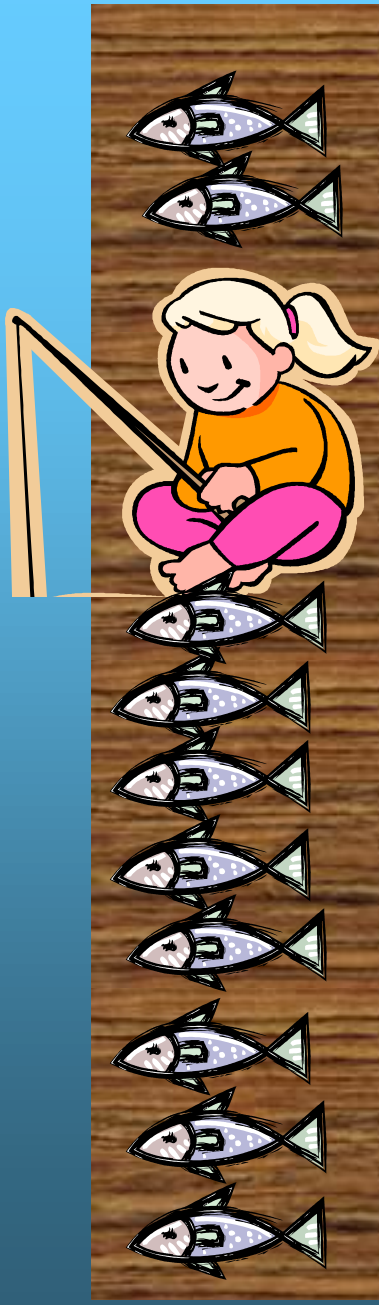

Congrats!

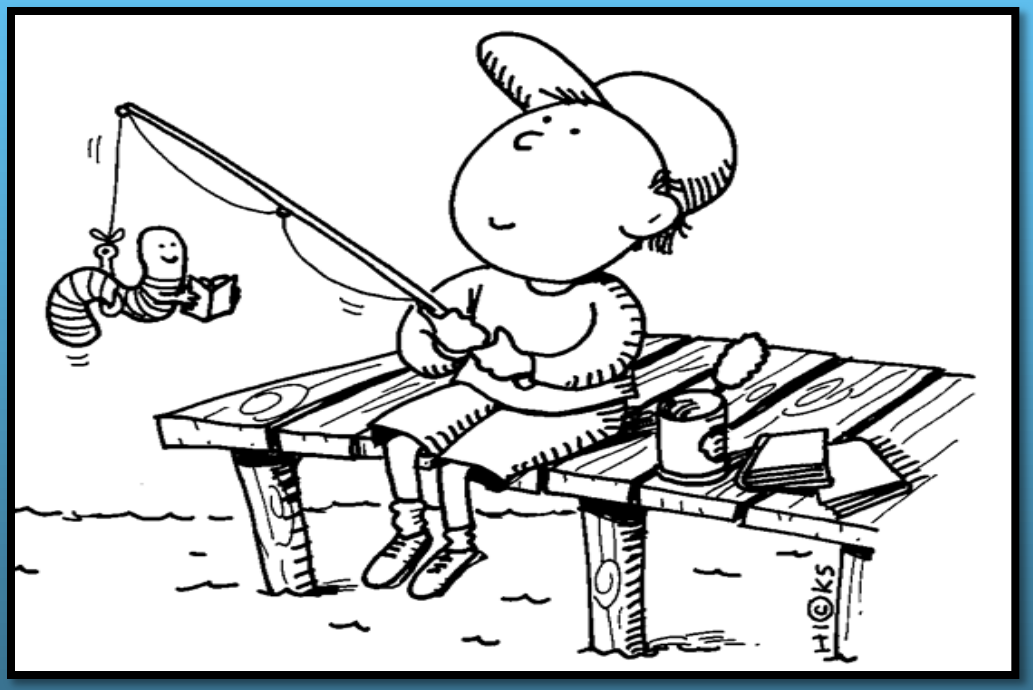

You've caught 10 fish for supper!

Thanks for Goin' Fishin'!